MODULE 6: MY CLIMATE - WHAT IS CHINA'S CLIMATE LIKE?

STUDENT ACTIVITY 1, 2 &3

The climate of a place is affected by global and local influences. You can find out more about these in the section 'What is climate?'

It's easy to mix up climate and weather. Here's a simple way to think about it: climate is what we expect at any given time of year (e.g. cold winters) and weather is what we get (e.g. rain).

Climate is the long term average of daily weather conditions allowing for seasonal variations and viewed on a regional scale. The climate of a place is often illustrated by using climate graphs showing temperature as a line graph and precipitation as columns throughout the year or by maps of summer and winter norms.

Below are climate graphs for places in China. The map shows their approximate location.

GRAPHIC 6.1

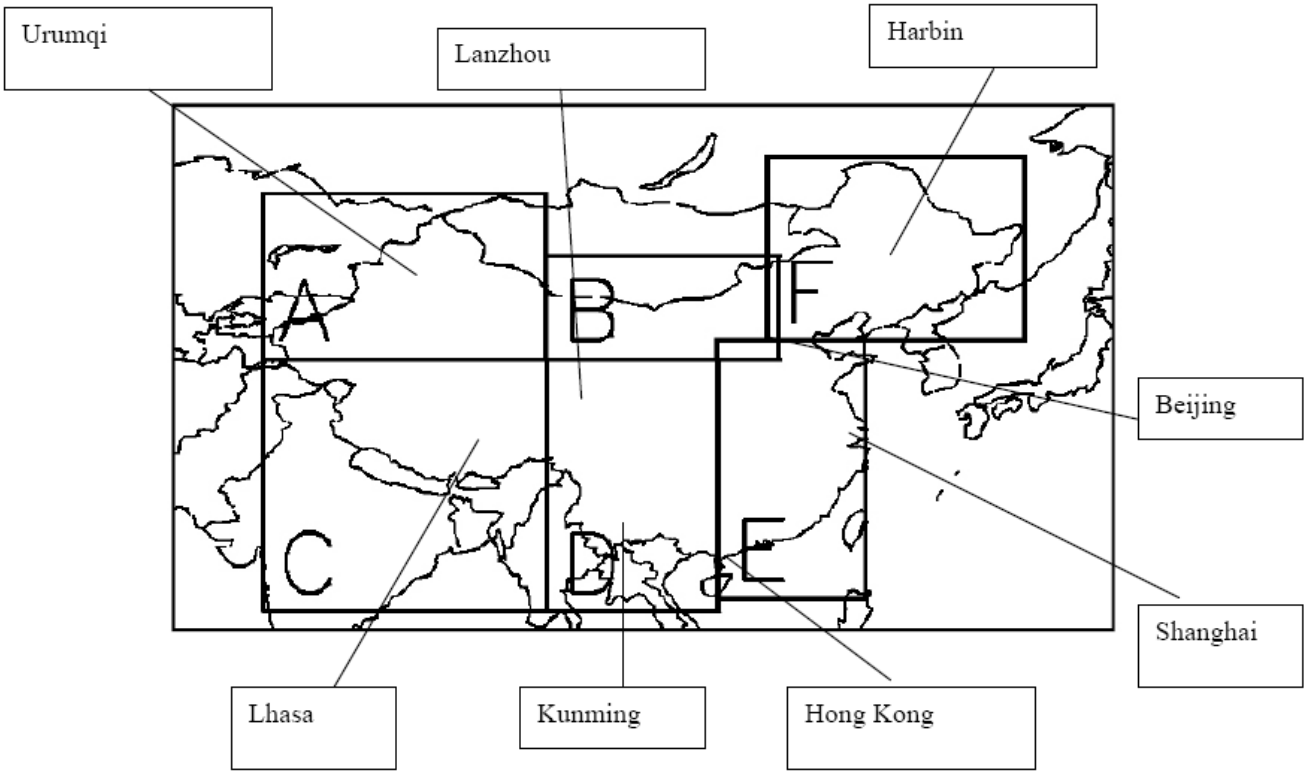

© free for non-commercial educational use. For the references and sources of the information used in these activities please see www.climate4classrooms.org

GRAPHIC 6.2

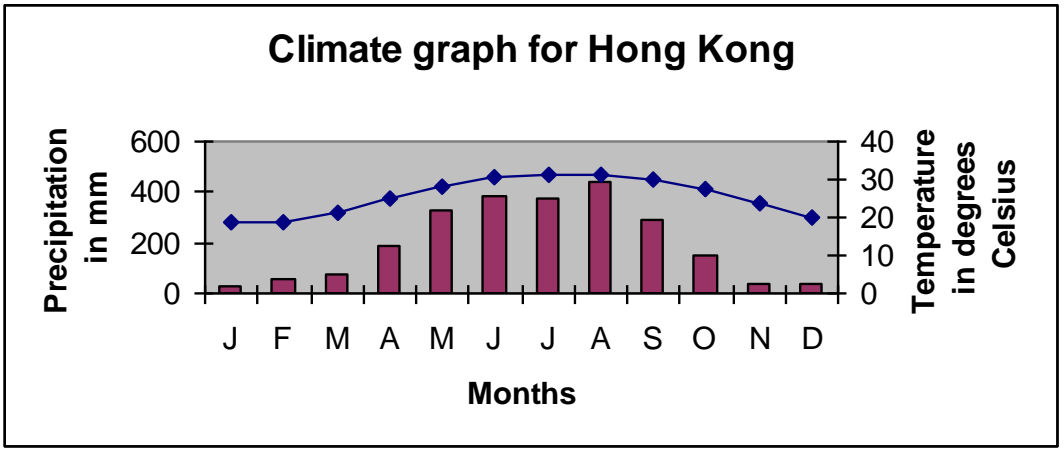

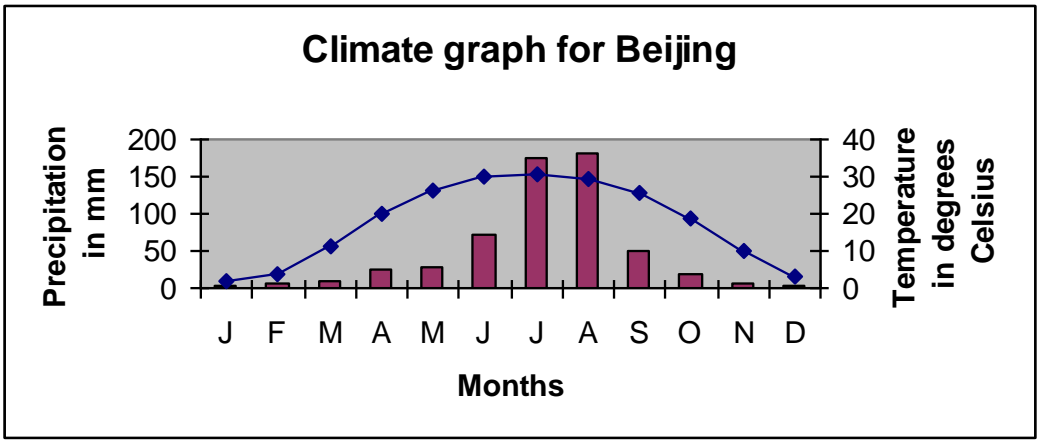

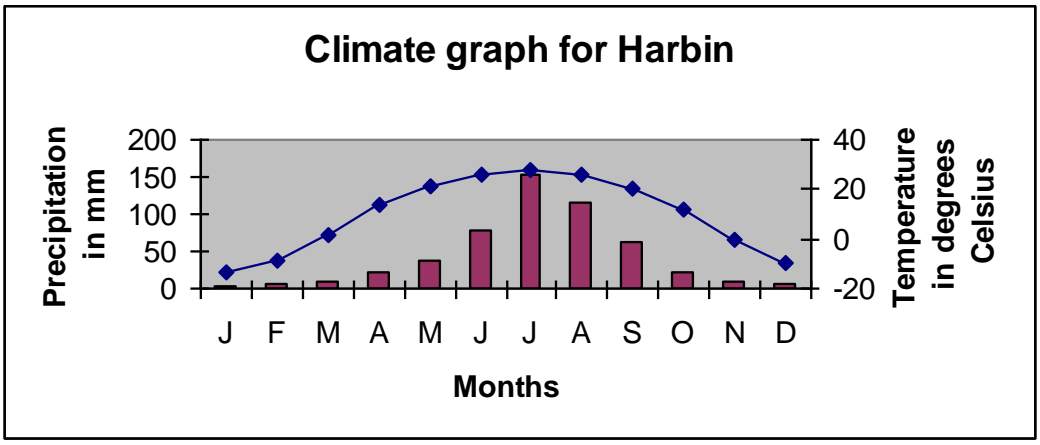

© free for non-commercial educational use. For the references and sources of the information used in these activities please see www.climate4classrooms.org

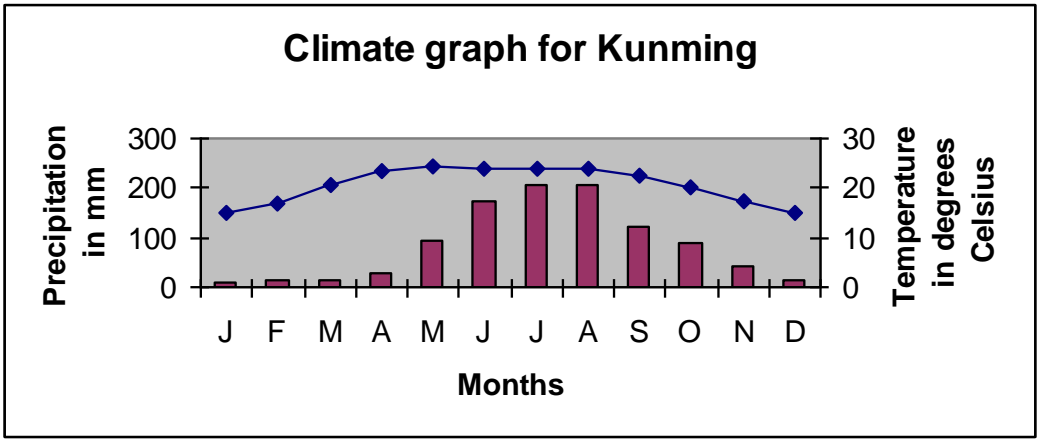

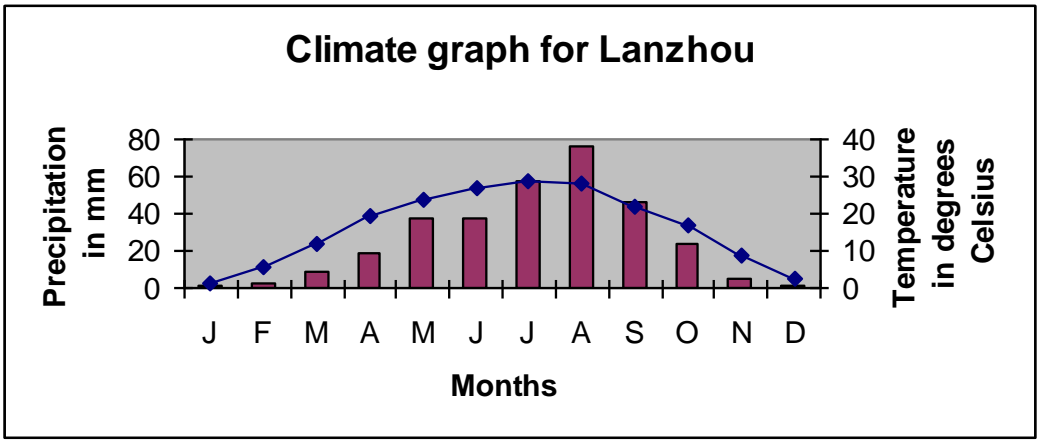

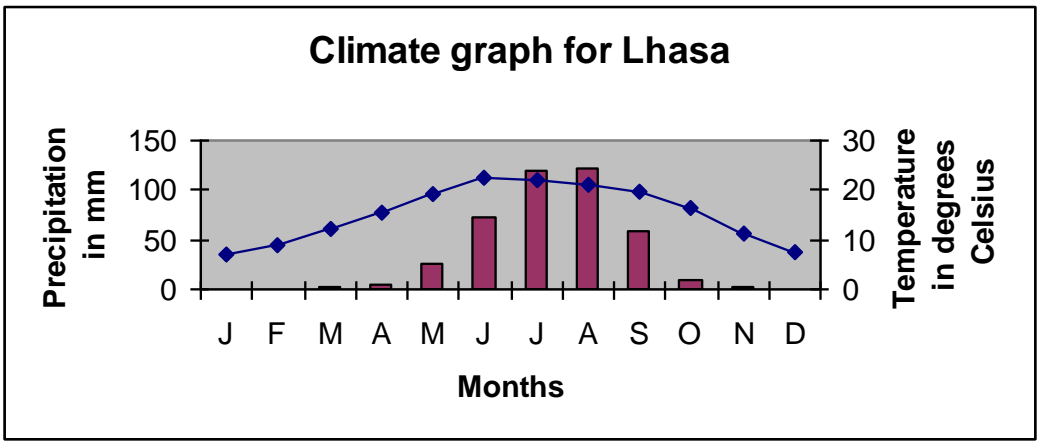

© free for non-commercial educational use. For the references and sources of the information used in these activities please see www.climate4classrooms.org

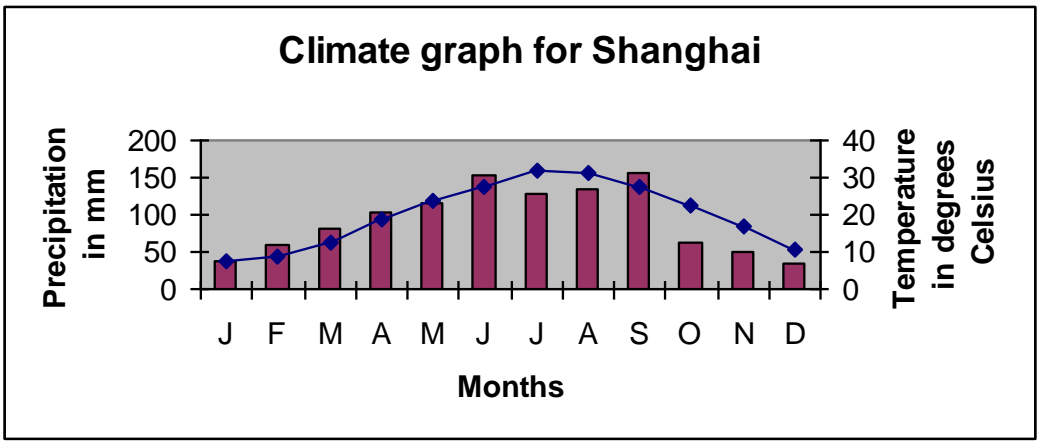

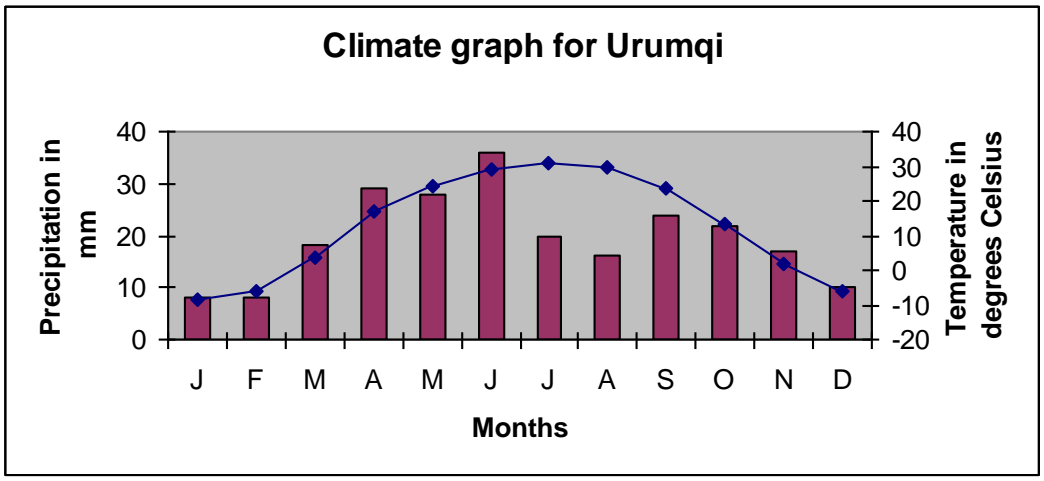

ACTIVITY ONE

For each of the graphs:

1. What is the maximum and minimum temperature for the year?
2. What is the temperature range (the difference between the warmest and the coldest month)?
3. What is the total rainfall?
4. Which is the wettest month?
5. Which is the driest month?
6. Which months have the most rainfall? What season is this?

ACTIVITY TWO

1. Look at a topographical Atlas map of China. Which of the factors affecting climate are responsible for the climate at each of the locations?
2. What global climatic influences affect China's climate?
3. Are they the same all the year round

ACTIVITY THREE

Write a paragraph describing China's climate summarising the points you have noted above.

→ **PERSONAL ACTIVITY**

Which of the climate graphs is most like the place where you live?

© free for non-commercial educational use. For the references and sources of the information used in these activities please see www.climate4classrooms.org