Temperatures

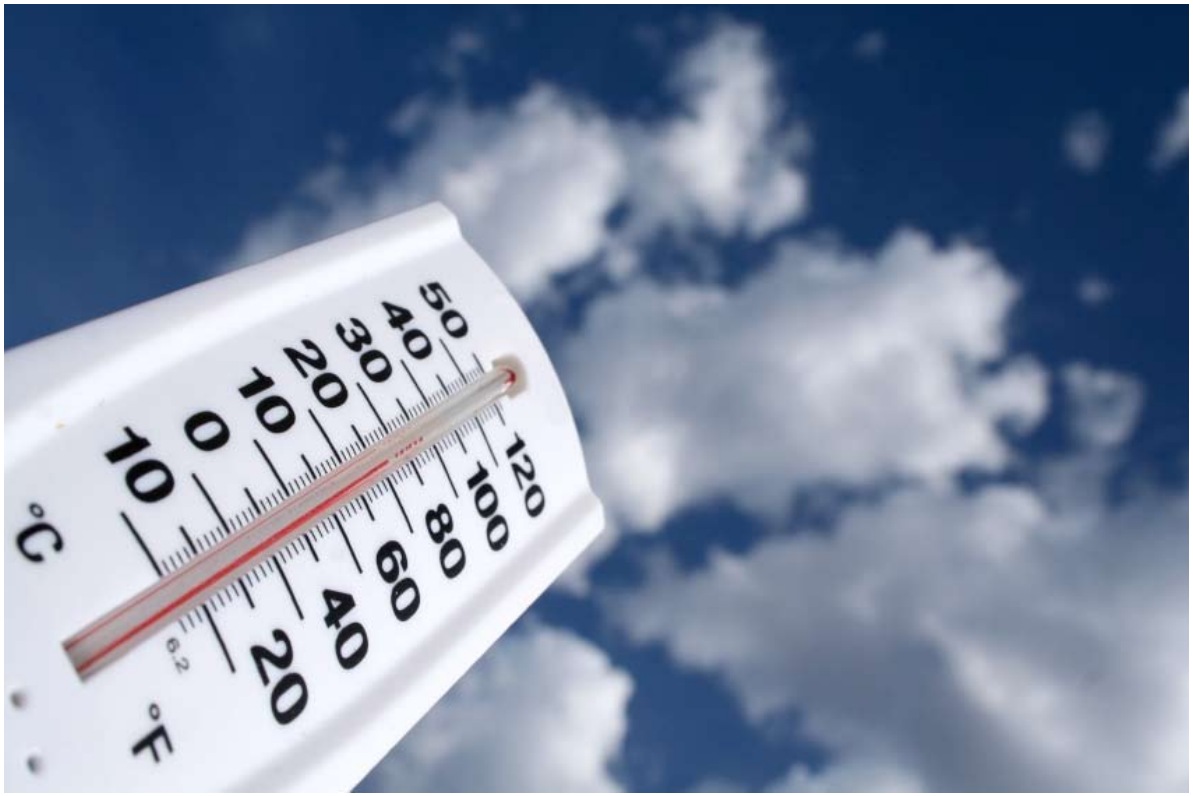

Met Office

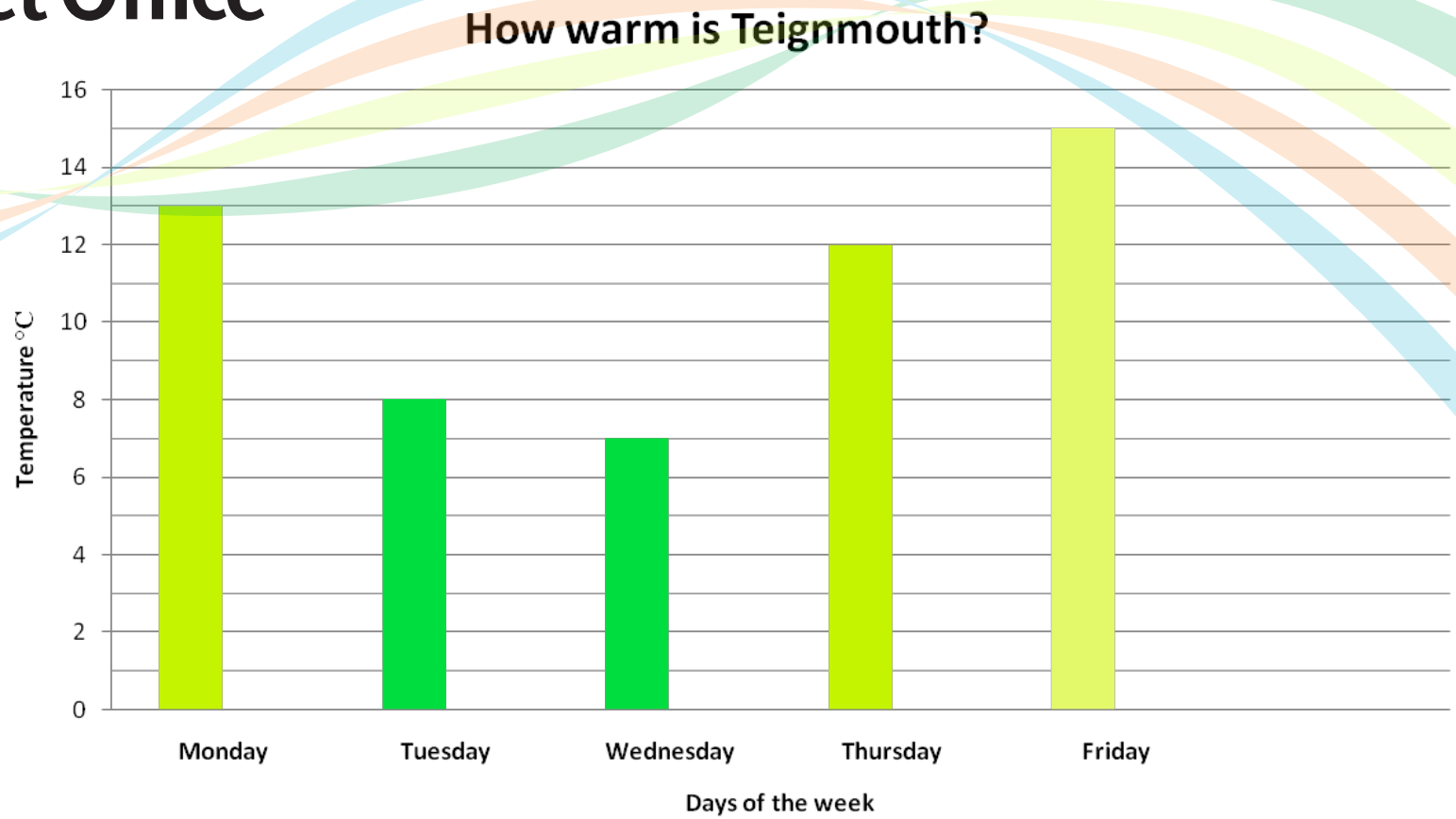

- What was the temperature on Wednesday?
- What was the warmest day of the week?
- Which days were warmer than Tuesday?
- Was Thursday cooler than Monday?
- What was the difference in temperature between the hottest day and the coolest day?

What is weather?

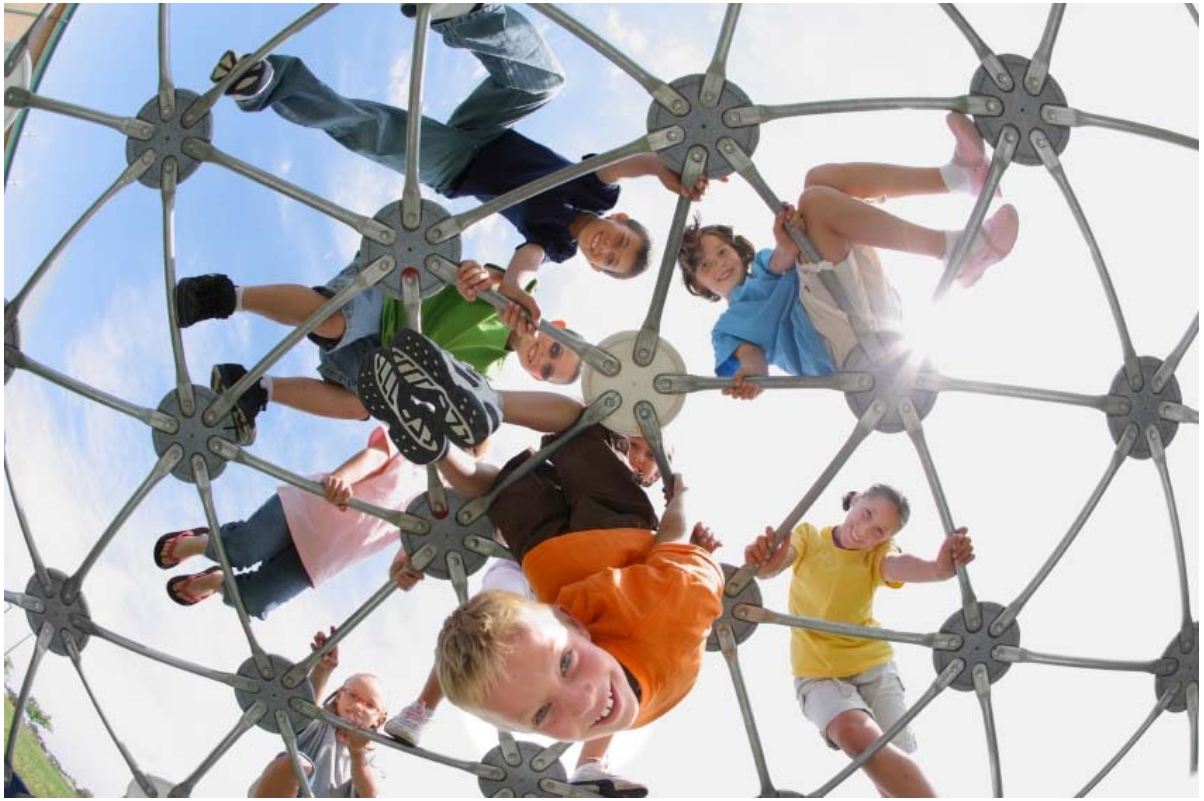

Weather is all around us all the time.

Met Office

We can use a thermometer to measure temperatures.

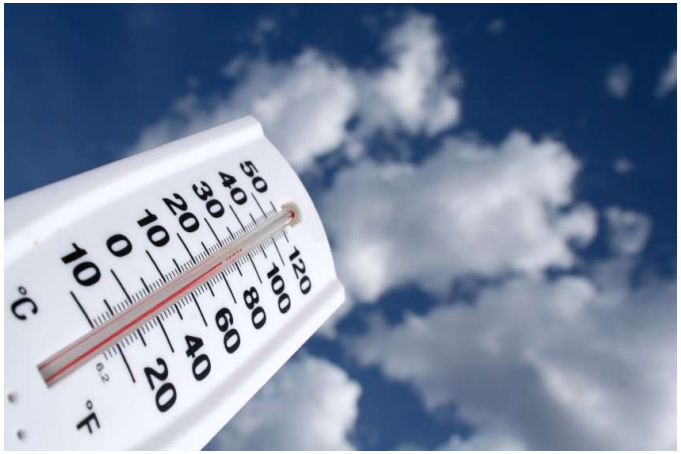

www.standards.dfes.gov.uk/primaryframework/downloads/SWF/thermometer.swf

Met Office

The temperature tells us how hot or cold it feels outside.

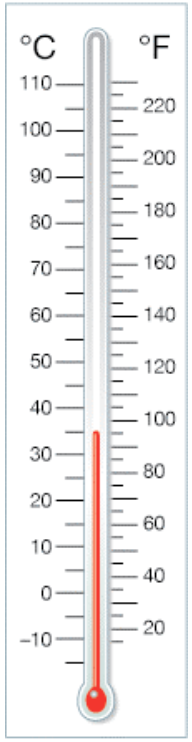

High temperature means hot weather.

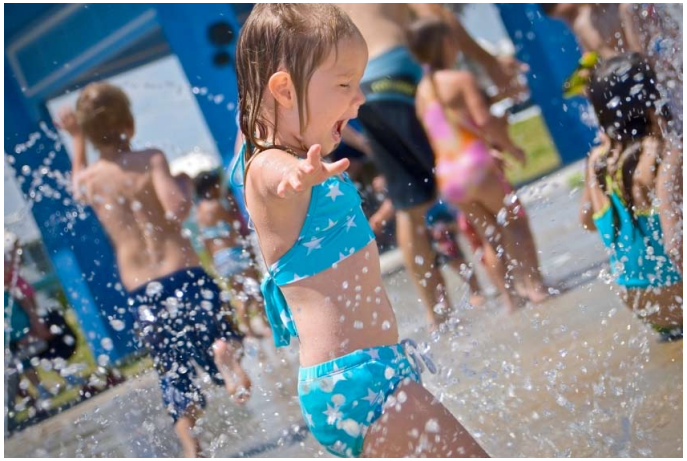

Low temperature means cold weather.

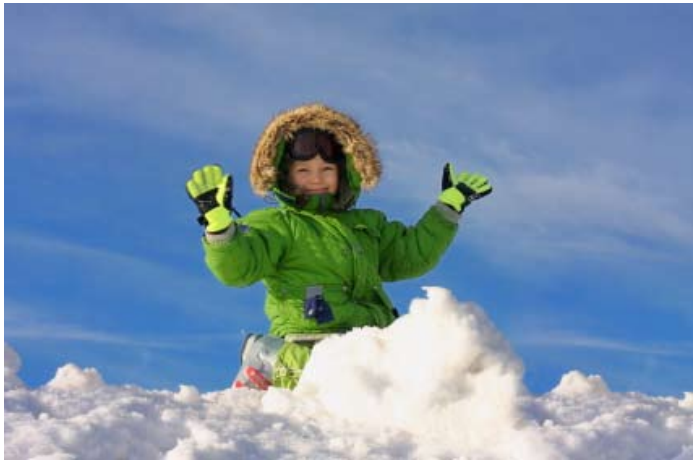

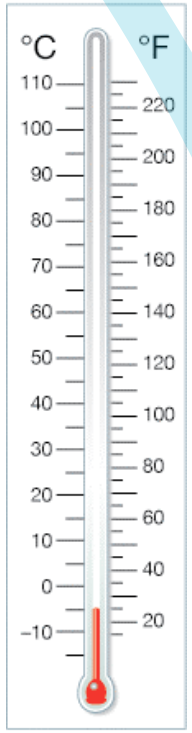

The wind speed tells us how strong the wind feels.

A gentle breeze

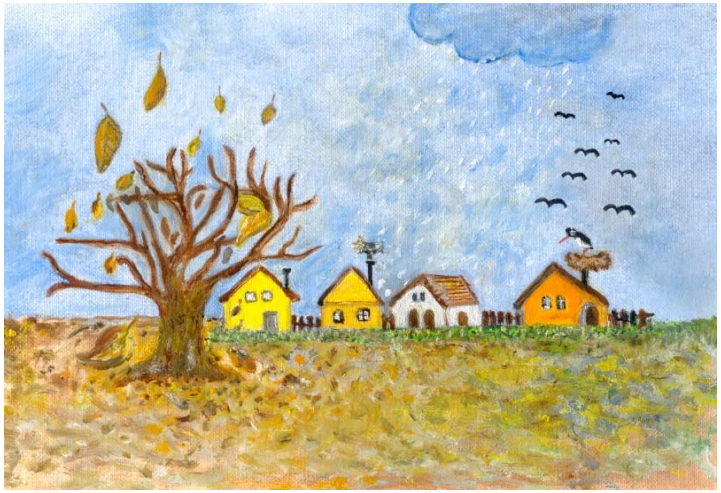

The air moves very slowly.

Wind speed 5 mph

A very windy day

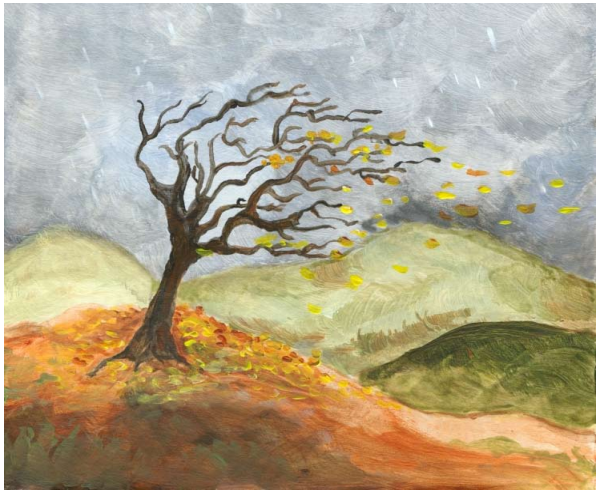

The air moves very quickly.

Wind speed 20 mph

Met Office

Weather is made up of different things.

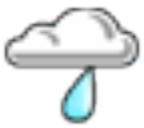

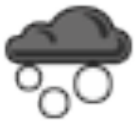

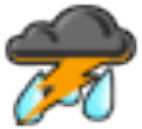

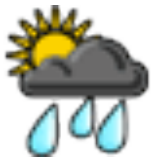

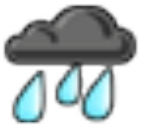

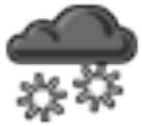

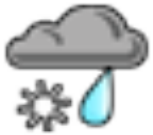

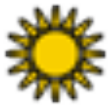

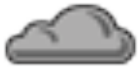

Can you guess what they are?

What is the weather like today?

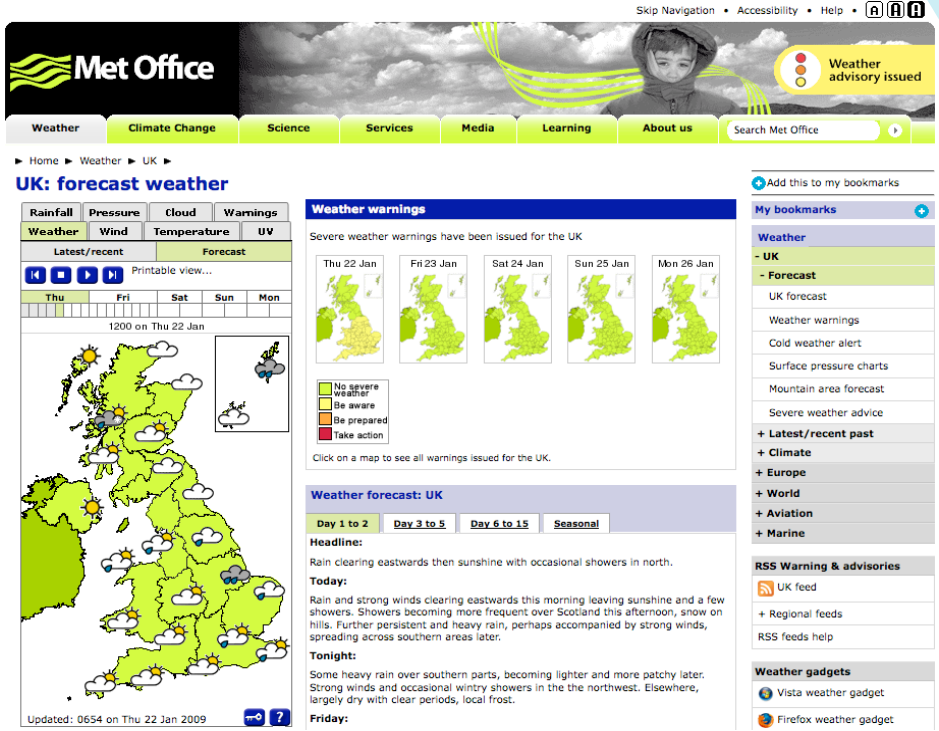

- Can you measure the temperature outside?
- Can you describe the weather today?
- Can you find information about the weather using the internet?

www.metoffice.gov.uk/weather/uk/uk_latest_weather.html

Met Office

We are now going to start our own weather diary for five days.

Fill in the boxes for today's weather in your Weather Diary.

Day	Temperature °C	Rainfall mm	Wind speed mph	Weather
Monday				
Tuesday				
Wednesday				
Thursday				
Friday				

What information does your bar chart give you?

1. What was the temperature on Wednesday?

What information does your bar chart give you?

1. What was the temperature on Wednesday?
2. What was the warmest day of the week?

What information does your bar chart give you?

1. What was the temperature on Wednesday?
2. What was the warmest day of the week?
3. Which days were warmer than Tuesday?

What information does your bar chart give you?

1. What was the temperature on Wednesday?
2. What was the warmest day of the week?
3. Which days were warmer than Tuesday?
4. Was Thursday cooler than Monday?

What information does your bar chart give you?

1. What was the temperature on Wednesday?
2. What was the warmest day of the week?
3. Which days were warmer than Tuesday?
4. Was Thursday cooler than Monday?
5. What was the difference in temperature between the hottest day and the coolest day?