MODULE 8: HOW IS INDONESIA'S TEMPERATURE CHANGING SEASONALLY?

STUDENT ACTIVITY 1-4

In Module 7 you learnt the effects on annual temperature if there was an increase in emissions in keeping with scenario A2. Indonesia's climate is seasonal and varies according to which region is studied. Because the northern and southern hemispheres experience different seasons at different times of the year the months of the year are used in these graphs rather than the names of the seasons so that comparisons across the globe can be made.

ACTIVITY ONE

This activity uses Graphic 8.1 to show the temperature changes during December, January and February, the winter season in Indonesia. A larger version is available on the website.

GRAPHIC 8.1

2030s

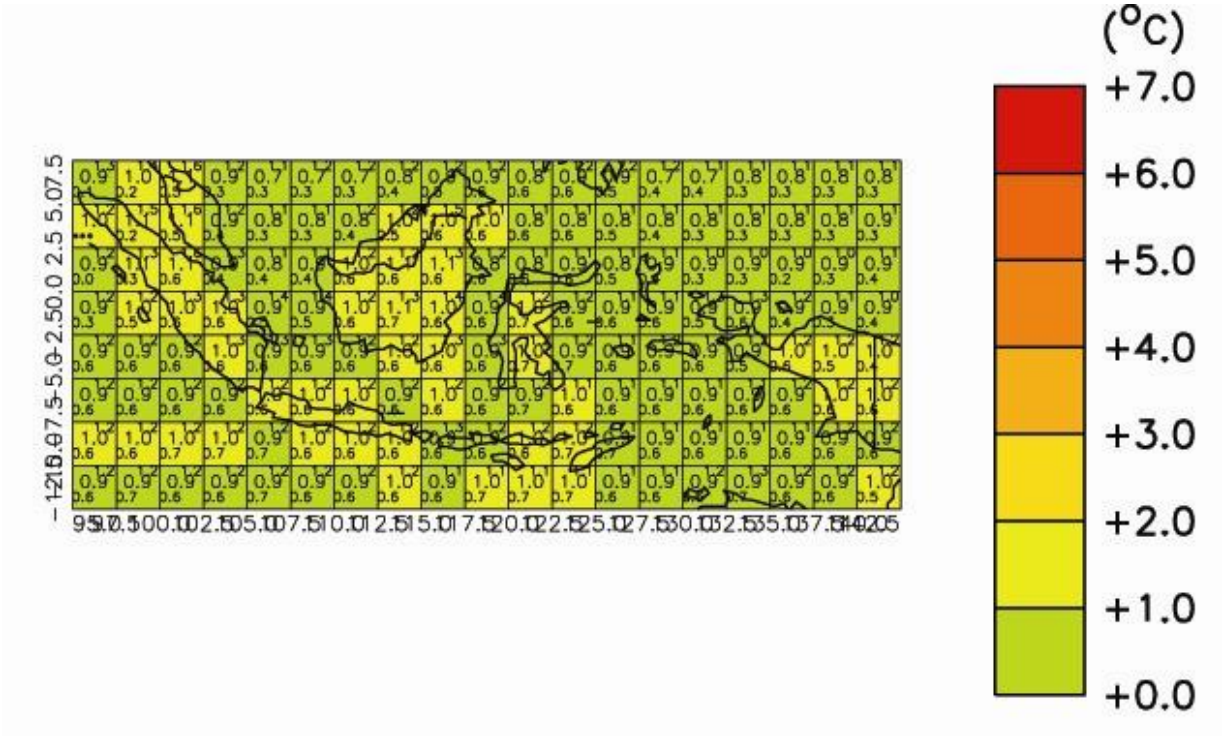

© free for non-commercial educational use. For the references and sources of the information used in these activities please see www.climate4classrooms.org

2060s

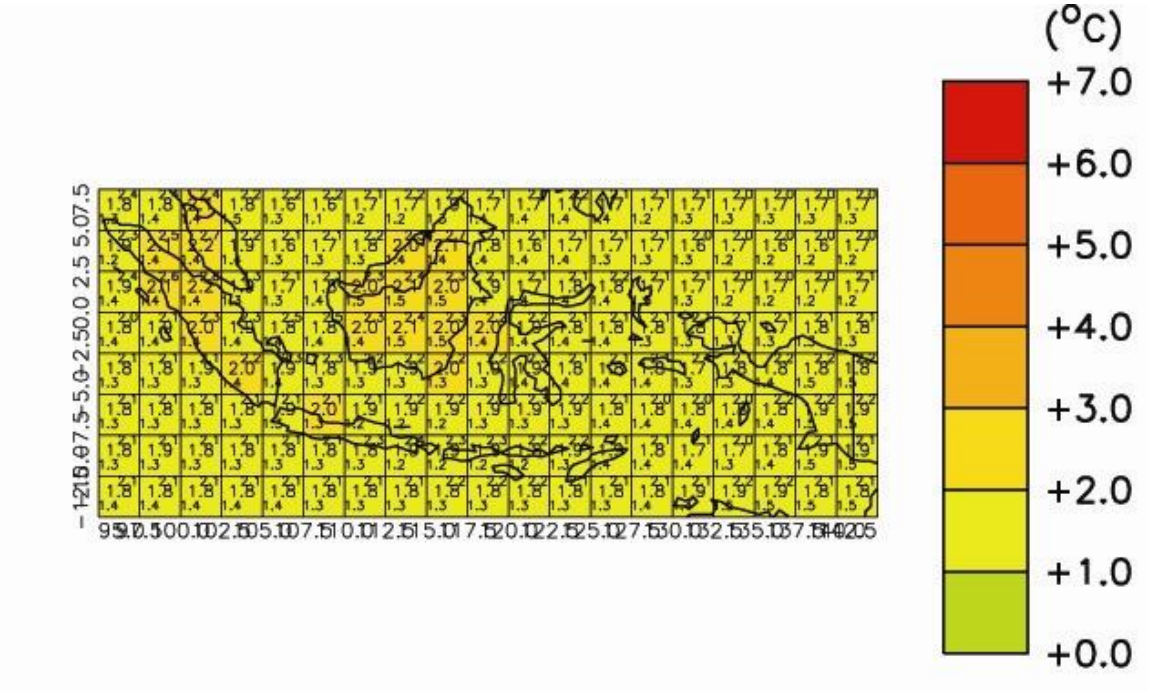

2090s

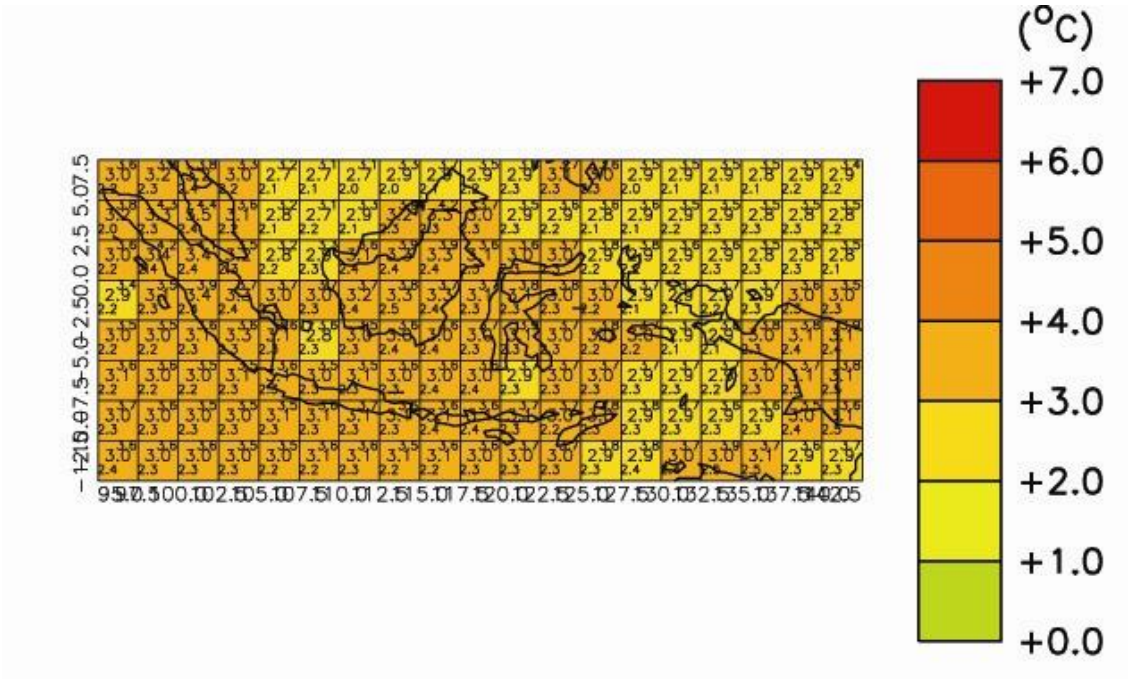

- All values are temperature anomalies – the variation compared to average temperatures from 1970 to 1999.
- Areas shaded deep red will be 7°C hotter than average temperatures from 1970 to 1999. Whereas, areas shaded green will be the same.
- The tiny numbers in the centre of each grid box is the average expected temperature; numbers in the upper and lower corners give the maximum and minimum temperatures. All the temperatures are in degrees Celsius.
- The numbers along the y axis are Latitude and the numbers on the x axis are Longitude

1. Which areas are most affected by the temperature changes in DJF?

© free for non-commercial educational use. For the references and sources of the information used in these activities please see www.climate4classrooms.org

ACTIVITY TWO

This activity uses Graphic 3.2 to show the temperature changes during March, April and May.

GRAPHIC 8.2

2030s

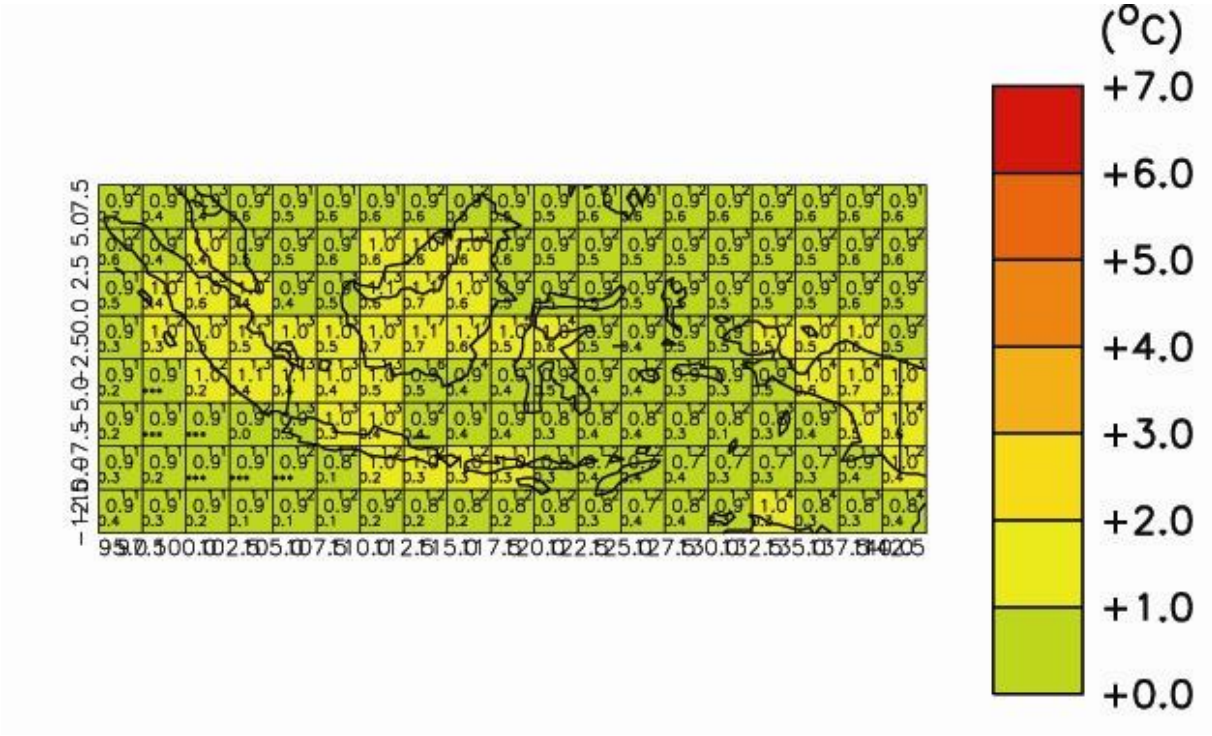

2060s

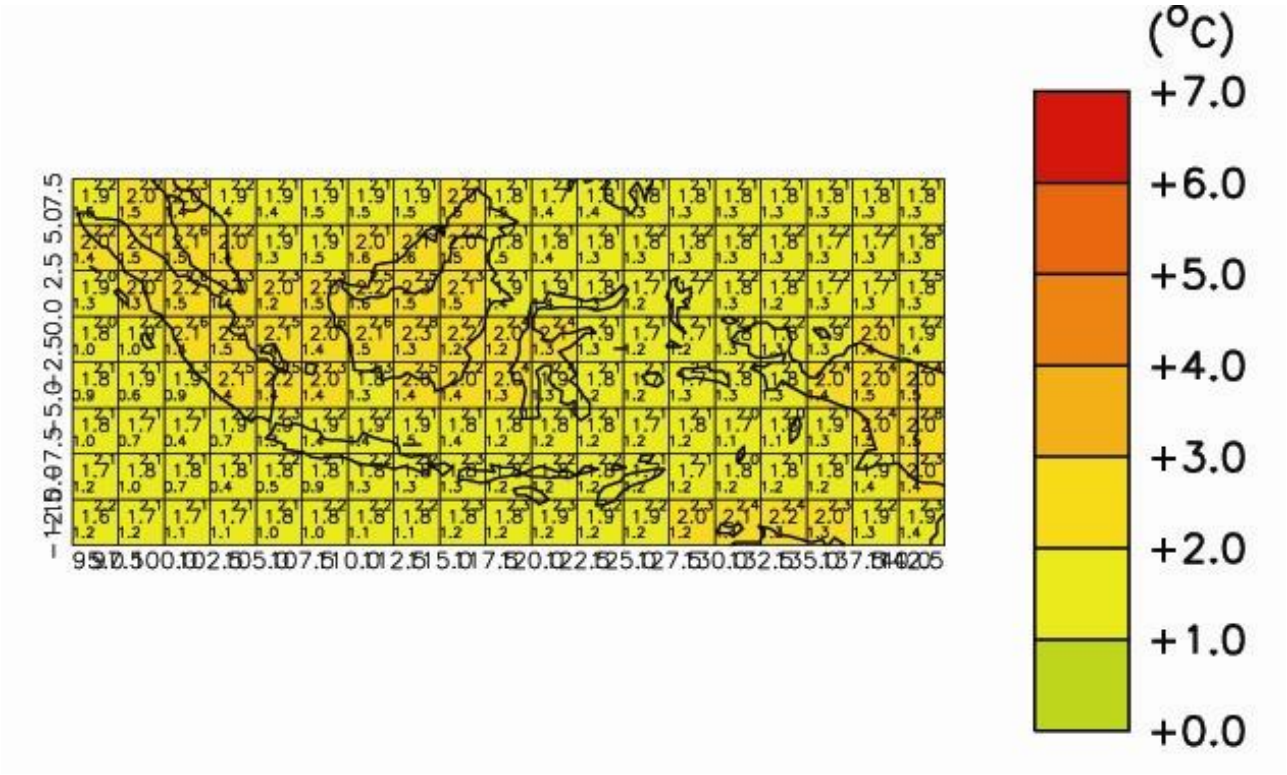

© free for non-commercial educational use. For the references and sources of the information used in these activities please see www.climate4classrooms.org

2090s

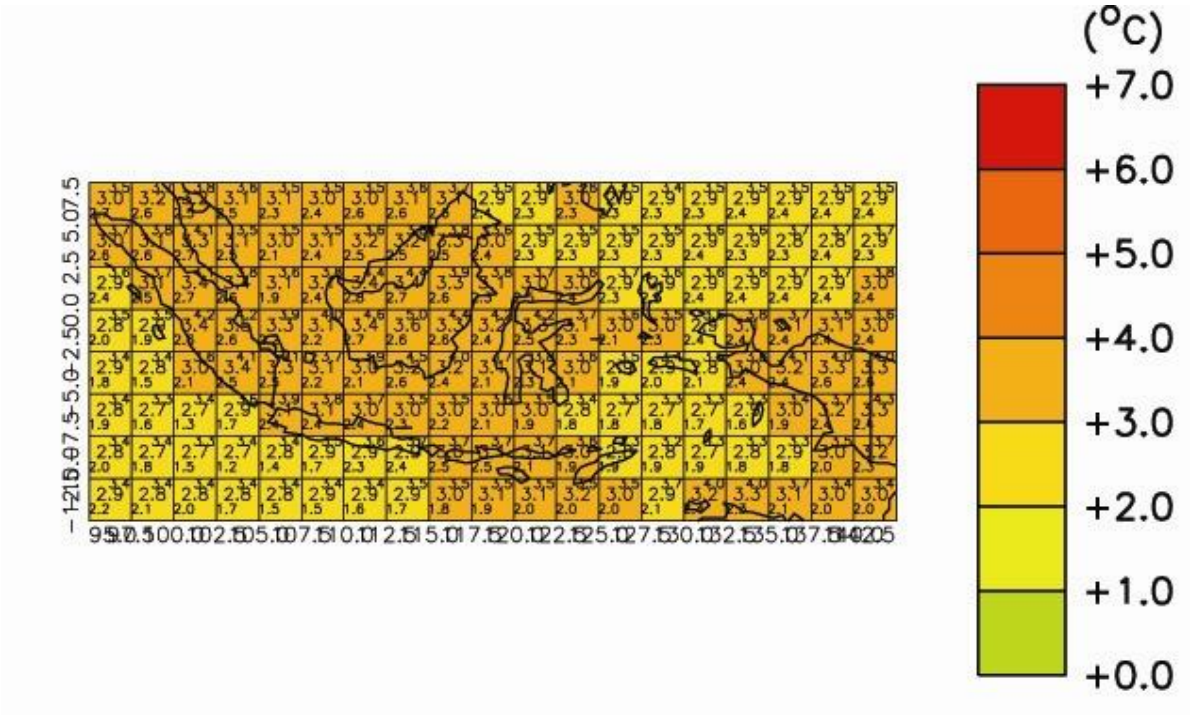

1. Which areas are affected most?
2. What is the average temperature increase for each decade shown at each of the locations studied in Module 1?

ACTIVITY THREE

This exercise uses Graphic 8.3 to look at the temperature changes during June, July and August.

GRAPHIC 8.3

2030s

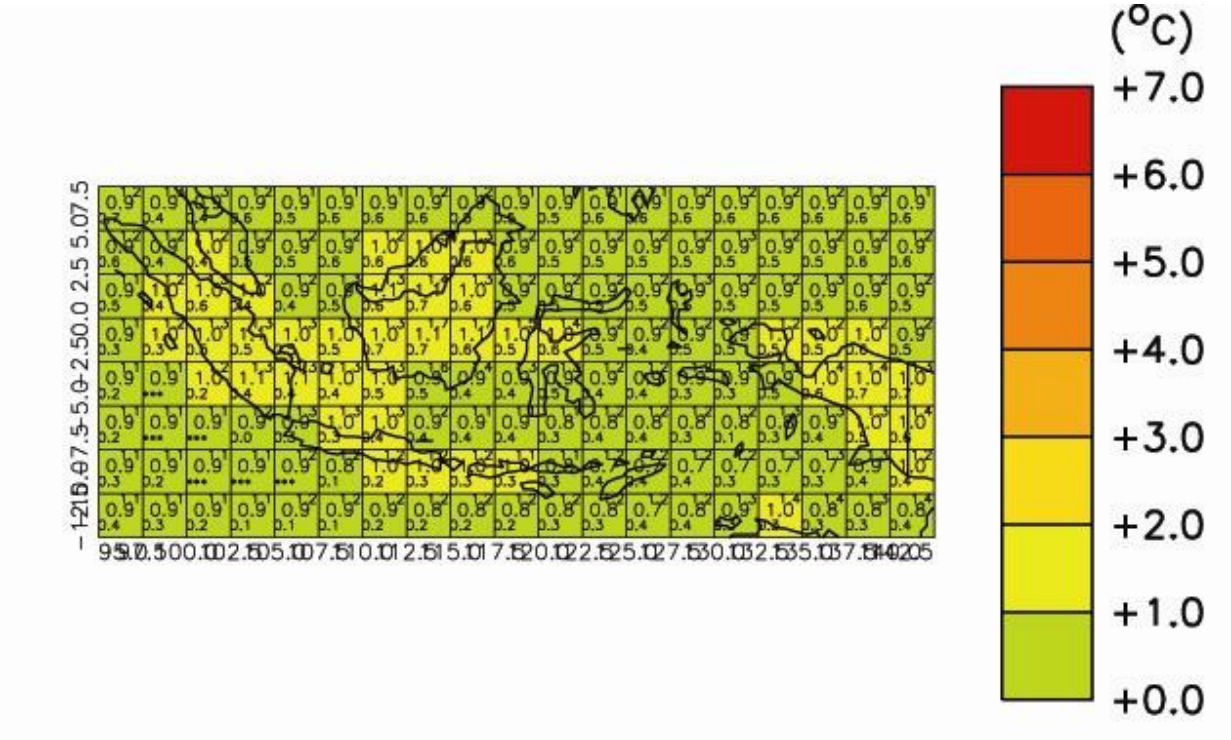

© free for non-commercial educational use. For the references and sources of the information used in these activities please see www.climate4classrooms.org

2060s

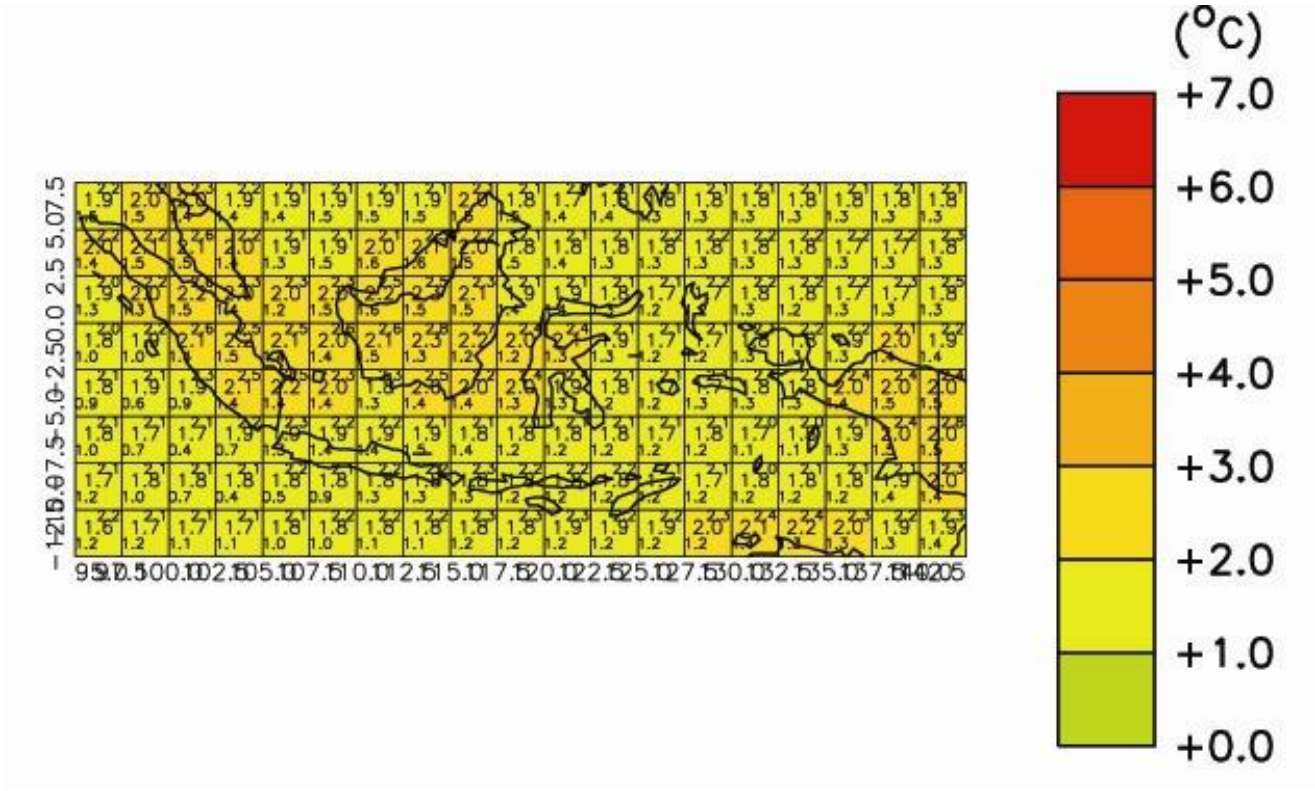

2090s

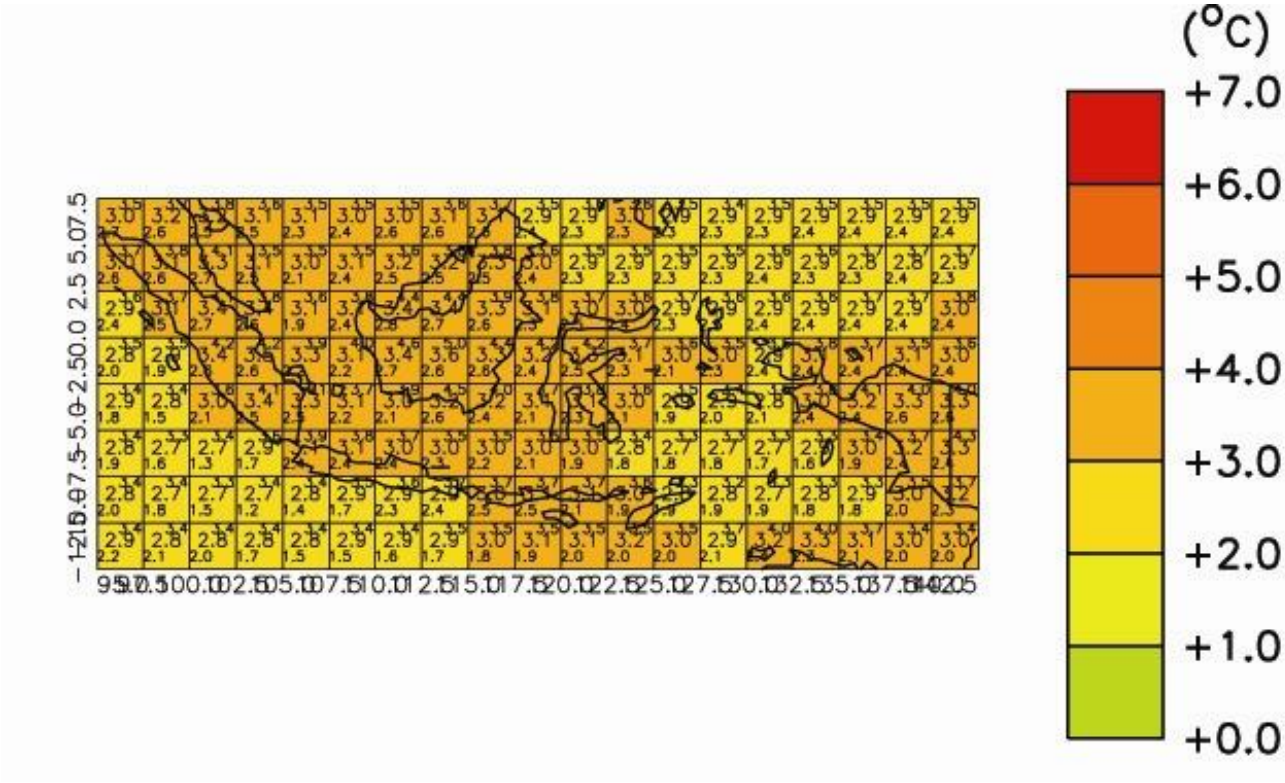

1. Describe what is happening to the temperatures at each of the eight locations from Module 1?

© free for non-commercial educational use. For the references and sources of the information used in these activities please see www.climate4classrooms.org

ACTIVITY FOUR

This exercise uses Graphic 8.4 to look at the temperature changes during September, October and November.

GRAPHIC 8.4

2030s

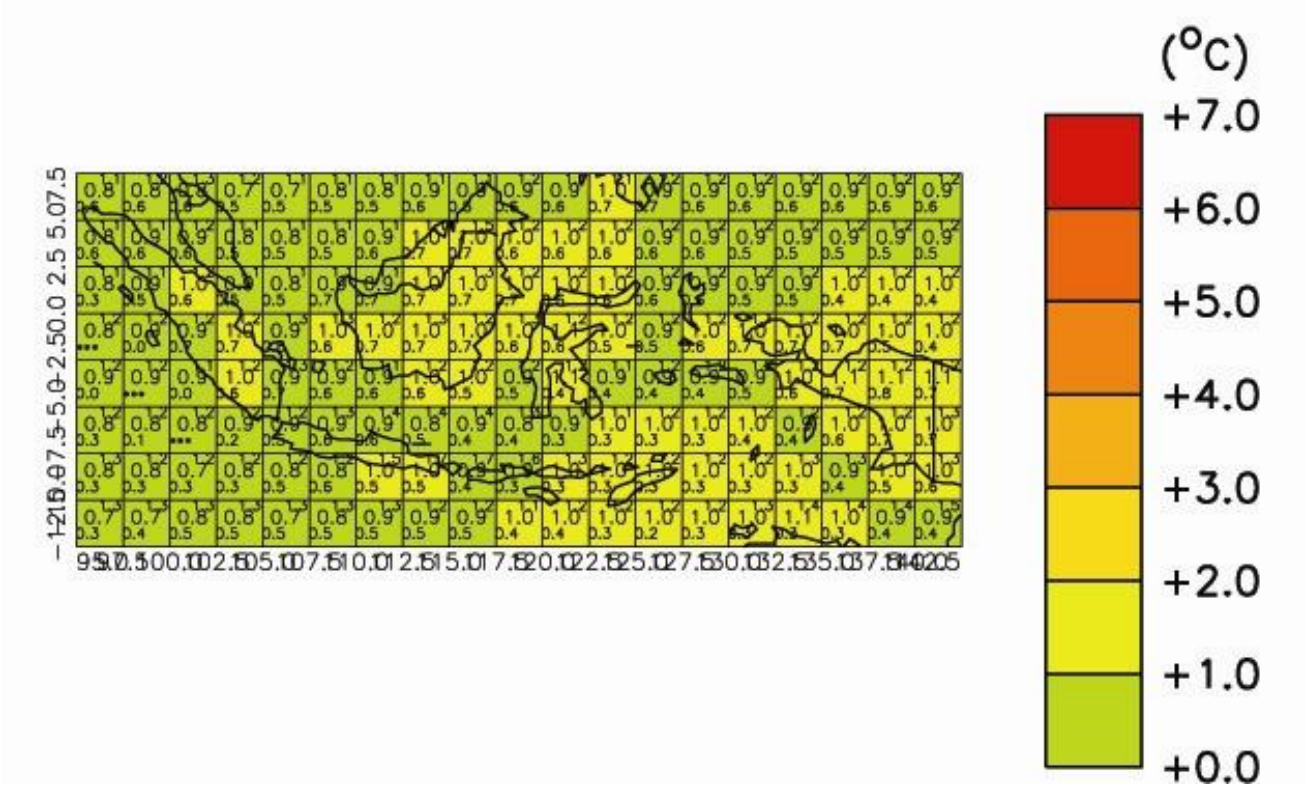

2060s

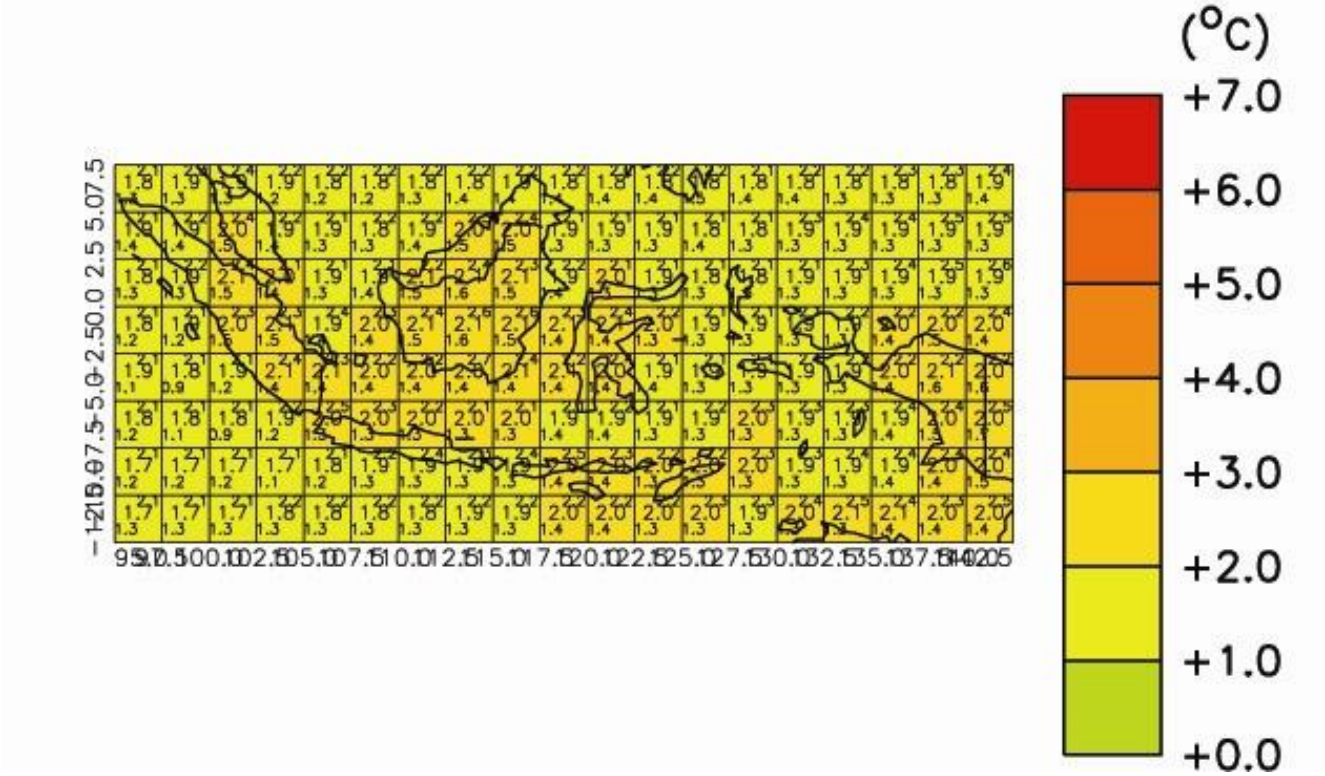

© free for non-commercial educational use. For the references and sources of the information used in these activities please see www.climate4classrooms.org

2090s

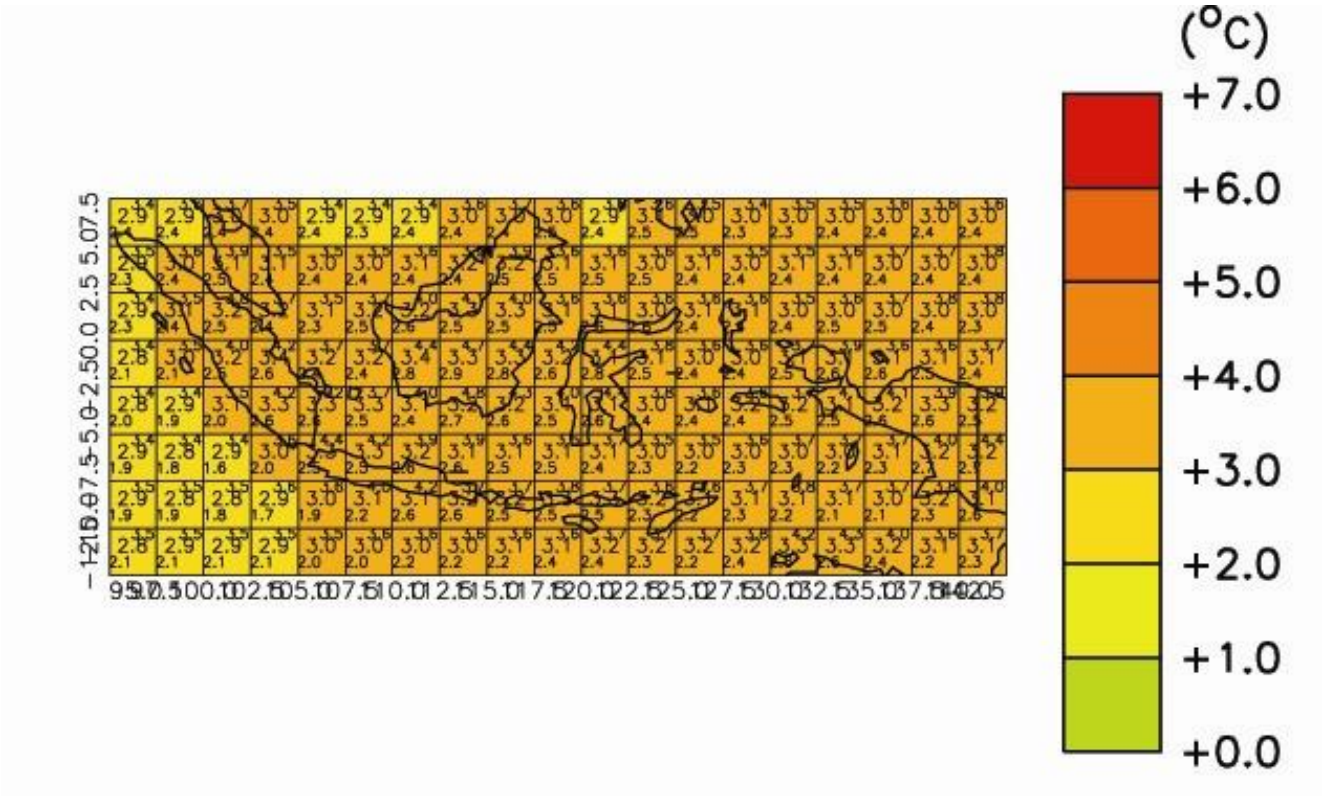

1. Describe what is happening at each of the locations studied in Module 6?
2. Which region has the greatest seasonal variation?
3. Looking at all the graphs which season has the greatest increase in temperature?

PERSONAL ACTIVITY

Have you noticed that the water in the sea or a lake seems much cooler than the land in spring and warmer in autumn?

© free for non-commercial educational use. For the references and sources of the information used in these activities please see www.climate4classrooms.org